0–10 000 Number Line

Mark the following numbers on each number line below.

1.

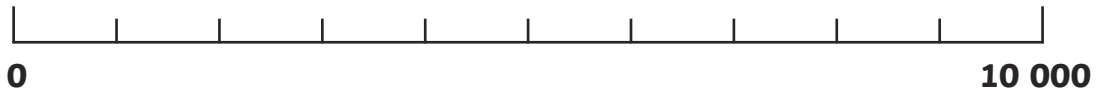

9 000
   2 000
   5 000

2.

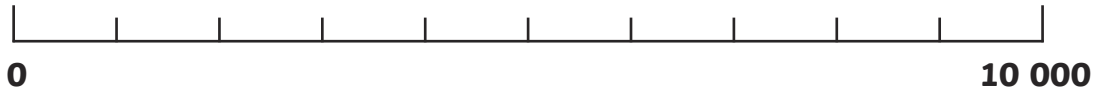

5 000
   2 500
   7 500

3.

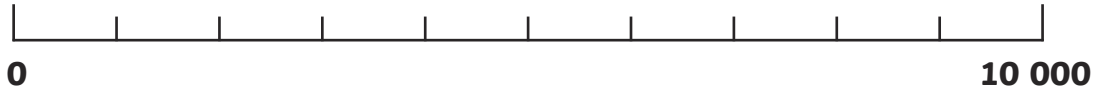

8 000
   3 000
   6 000

4.

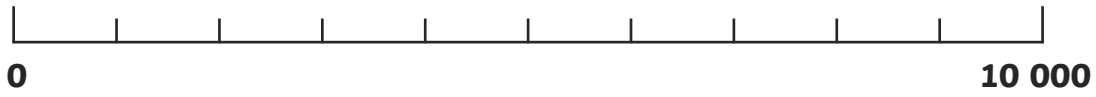

4 000
   7 000
   5 000

5.

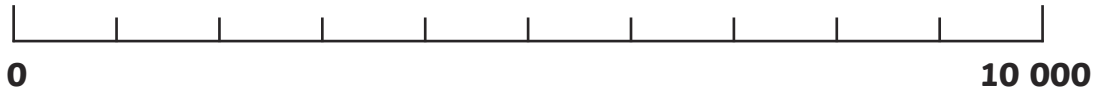

3 500
   7 500
   500

6.

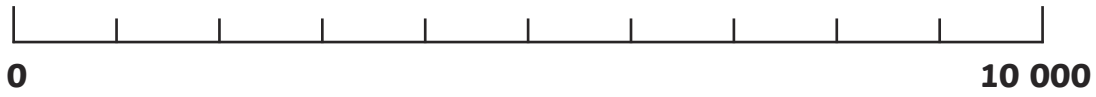

2 500
   9 000
   4 000

7.

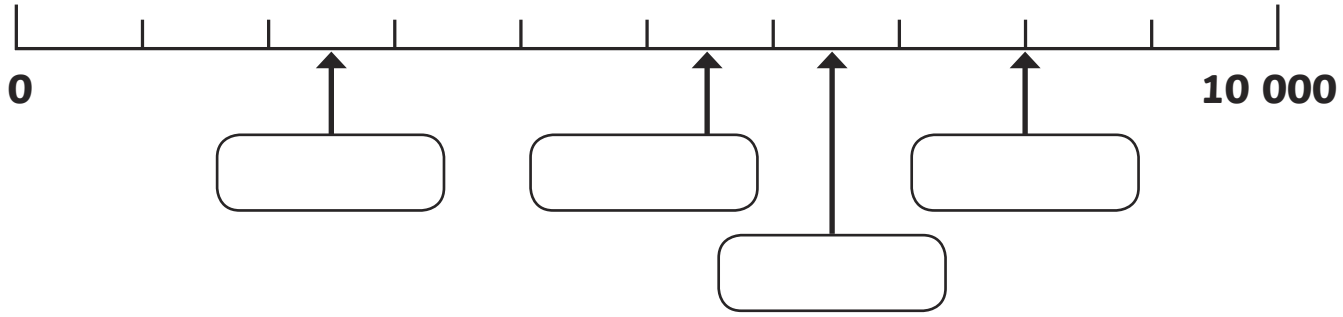

Estimate the value of the points marked on the number line below:

0–10 000 Number Line

Mark the following numbers on each number line below.

1.

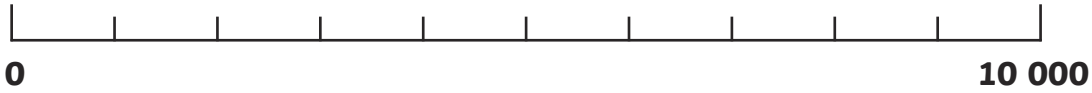

9 500
   2 500
   5 500

2.

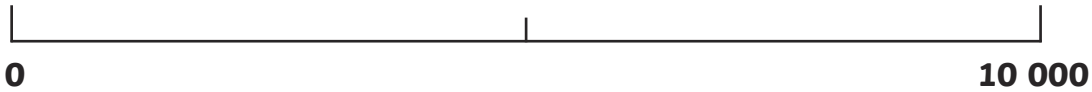

3 000
   6 000
   7 500

3. 500

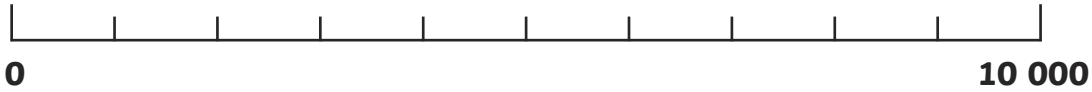

   4 750
   8 500

4.

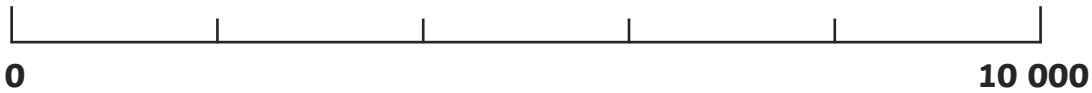

1 500
   6 500
   9 000

5.

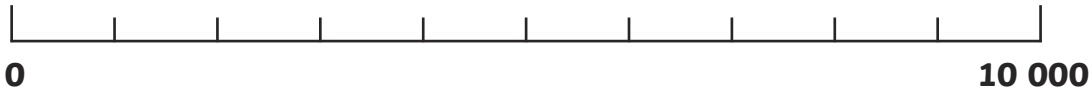

8 000
   5 500
   3 500

6.

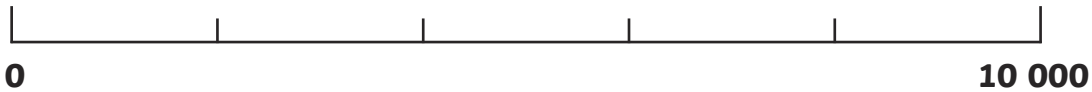

3 000
   8 500
   4 500

7.

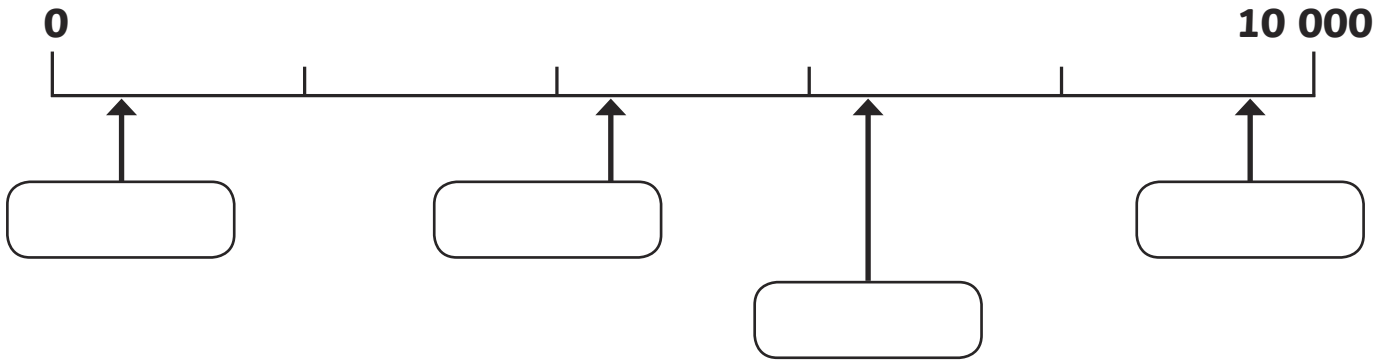

Estimate the value of the points marked on the number line below:

0–10 000 Number Line

Mark the following numbers on each number line below.

1. 250

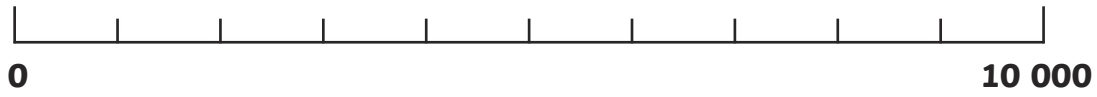

   6 700
   8 200

2.

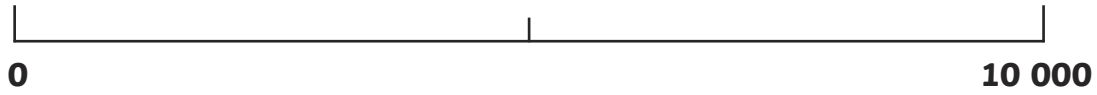

1 500
   9 250
   6 250

3.

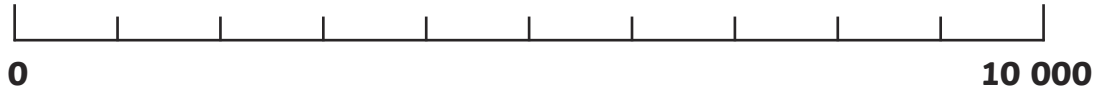

4 100
   300
   7 800

4.

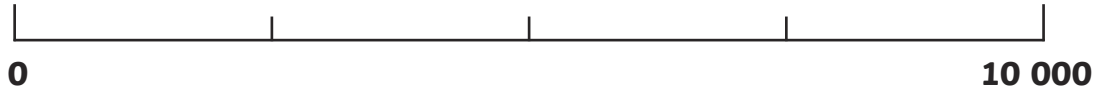

3 250
   8 750
   500

5. 750

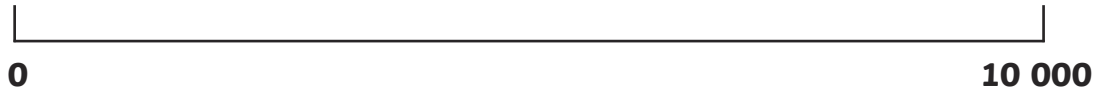

   5 200
   7 900

6.

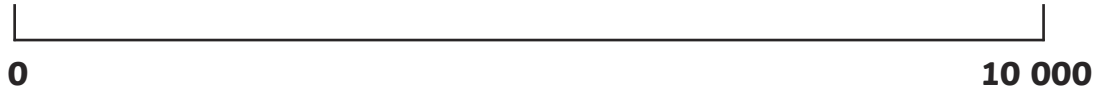

2 200
   8 600
   9 300

7.

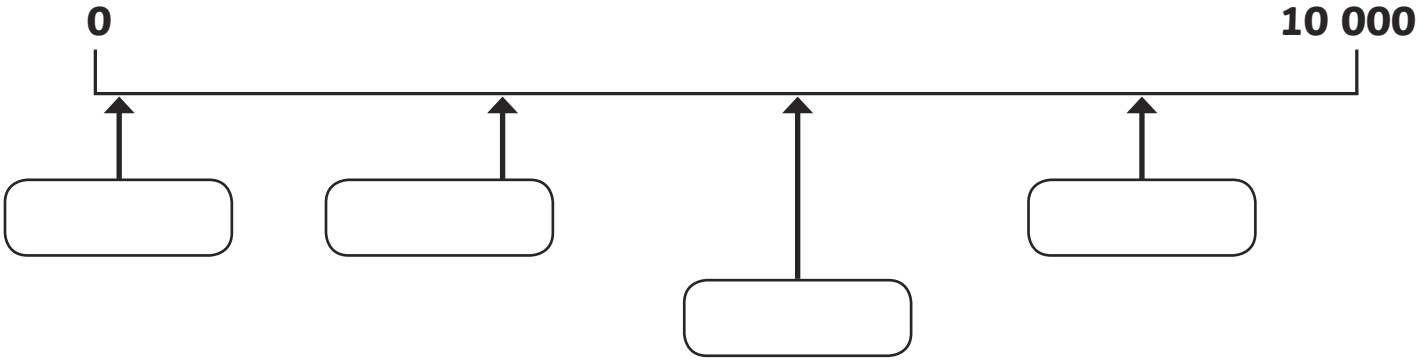

Estimate the value of the points marked on the number line below: